Запиши розв'язок числами.

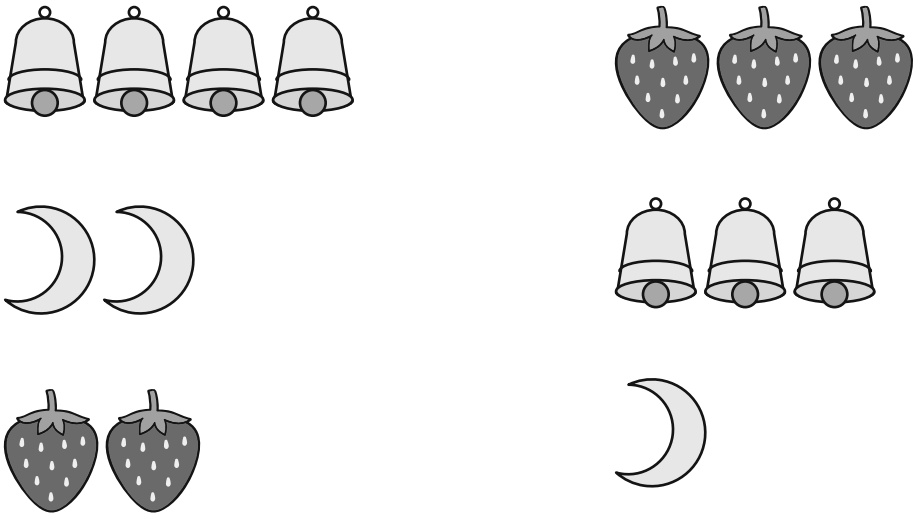

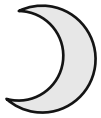	□ + □ = □
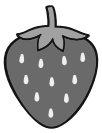	□ + □ = □
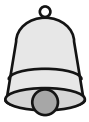	□ − □ = □

Намалюй по клітинках.

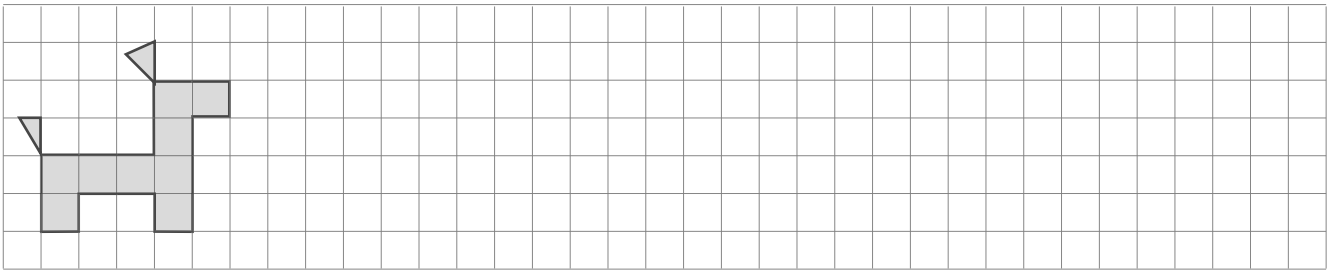

Всі права захищено, виключно для некомерційного використання покупцями основної версії зошита «Цікава математика», видавництво Вільний Вітер, www.vilnyi-viter.com.ua

Всі права захищено, виключно для некомерційного використання покупцями основної версії зошита «Цікава математика», видавництво Вільний Вітер, www.vilnyi-viter.com.ua